GHCI/MFM1P **Name: _____**
Date: _____

Problem Solving with Trapezoids

1.

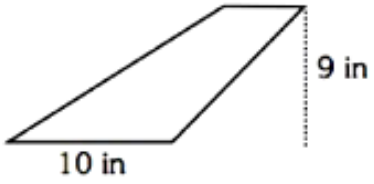

The area of the trapezoid is 72 in^2. What is the top base's length?

2.

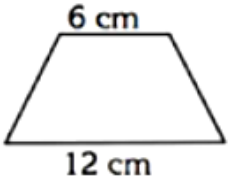

The area of the trapezoid is 36 cm^2. What is the height?

3.

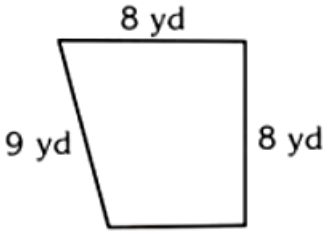

The area of the trapezoid is 56 yd^2. What is the perimeter?

4.

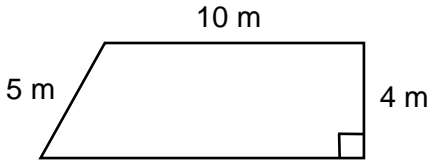

What is the perimeter of the trapezoid?

5.

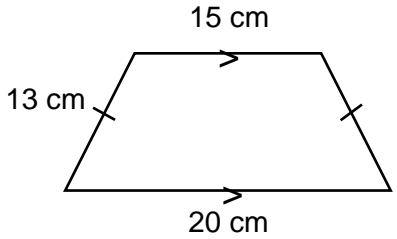

Determine the area and the perimeter of the trapezoid.