Name: _____

Measuring Angles

Use your protractor to measure each angle.

1.

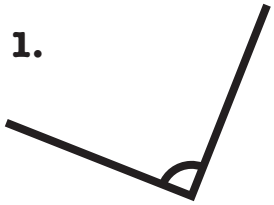

This angle is _____ degrees.

2.

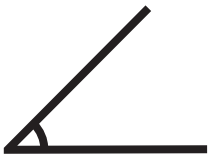

This angle is _____ degrees.

3.

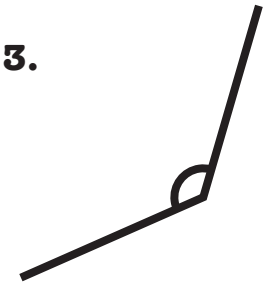

This angle is _____ degrees.

4.

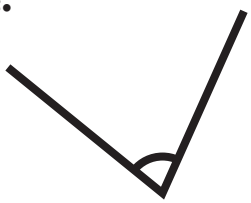

This angle is _____ degrees.

5.

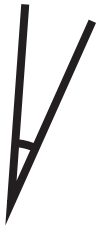

This angle is _____ degrees.

6.

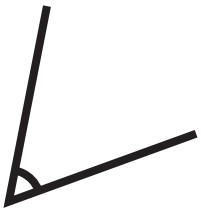

This angle is _____ degrees.

7.

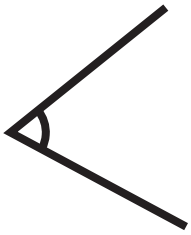

This angle is _____ degrees.

8.

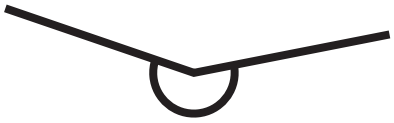

This angle is _____ degrees.

9.

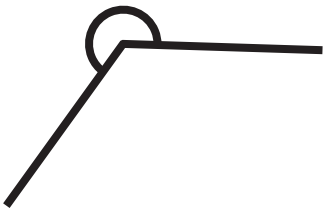

This angle is _____ degrees.

10.

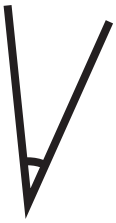

This angle is _____ degrees.

Created by: education.com
Copyright © 2012-2013 by Education.com

More worksheets at www.education.com/worksheets

Name:

Measuring Angles

Use your protractor to measure each angle.

1.

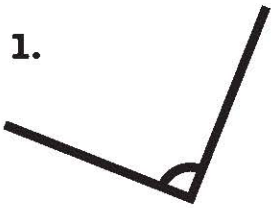

This angle is

90 degrees.

2.

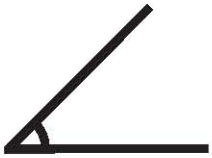

This angle is

45 degrees.

3.

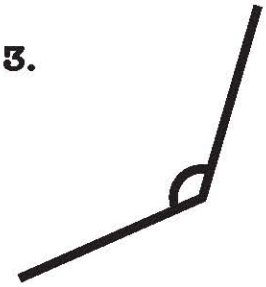

This angle is

130 degrees.

4.

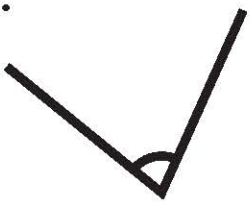

This angle is

75 degrees.

5.

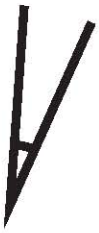

This angle is

20 degrees.

6.

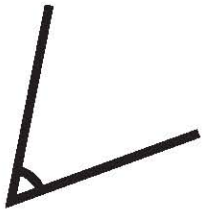

This angle is

59 degrees.

7.

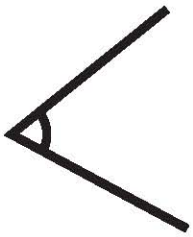

This angle is

67 degrees.

8.

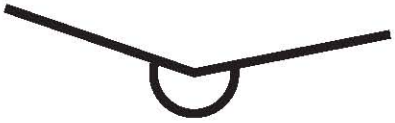

This angle is

210 degrees.

360° − top angle 150°

9.

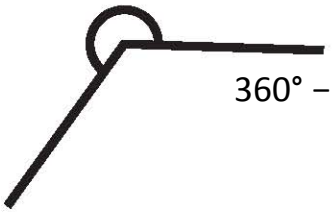

This angle is

236 degrees.

360° − bottom angle 124°

10.

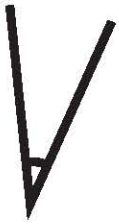

This angle is

30 degrees.

Created by: Copyright © 2012-2013 by Education.com More worksheets at www.education.com/worksheets